GRADE 3 TISMA 003 ENDTERM 1 EXAM

MATHEMATICAL ACTIVITIES GRADE 3 TERM 1 2023

1. **Fill in the place value chart**

	HUNDREDS	**TENS**	**ONE**
a.146			
b.213			
c.500			
d.92			

2. **Write the ordinal numbers.**
   a. March is the _____ month of the year.
   b. Sunday is the _____ day of the week.
   c. There are _____ months in a year.
3. **Circle the greater number**
   a. 216 213
   b. 406 510
   c. 918 920
4. **Work out**
   What is half of
   a. 18 _____
   b. 10 _____
   c. 6 _____
   d. 4 _____
5. **Which number comes after**
   a. 92 _____
   b. 86 _____
   c. 49 _____
6. **Colour a ½**
   a.

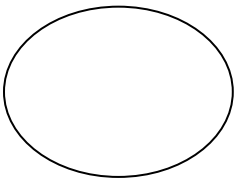

b.

c. 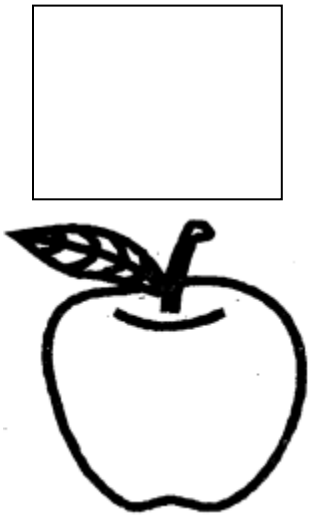

7. **Add**
   a. 328 + 11 = _____
   b. 428 + 40 = _____
   c. 100 + 206 = _____
   d. 92 + 7 = _____
   e. 13 + 42 = _____
8. **Who is taller?**
   a.

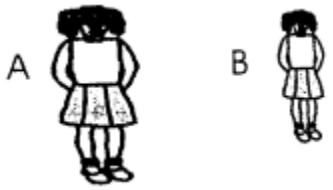

_____

   b.

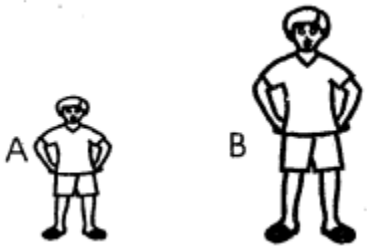

_____

9. **Subtract**
   a. 18 − 9 = _____
   b. 120 − 20 = _____
   c. 705 − 5 = _____
   d. 406 − 50 = _____
   e. 97 − 90 = _____
10. **Name these figures**

a.

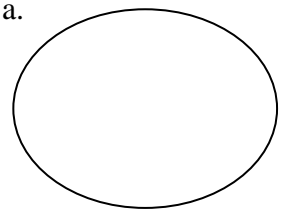

_____

b.

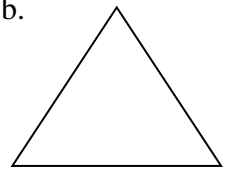

_____

c.

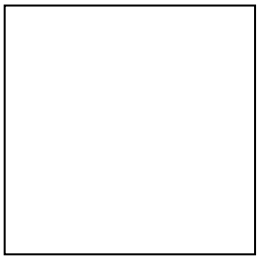

_____

d.

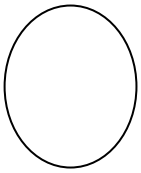

_____

e.

11. Ouma had 400 sweets, while his sister Janet had 202 sweets. How many sweets did they have altogether? _____
12. Caleb had 186 biscuits, he gave 80 biscuits to his son Job. How many sweets was he left with?_____

13. **<u>Two boys have</u>**
    _____legs
    _____heads
    _____hands
    _____mouths
14. **<u>Multiply</u>**
    a. $2 \times 2 =$ _____

b. $2 \times 4 =$ _____