KENYA EDUCATORS CONSULTANCY EXAMS

TISMA 004

CREATIVE ARTS AND SOCIAL STUDIES - GRADE 6 EXAMS TERM 2 OPENER 2023

CREATIVE ARTS ACTIVITIES

1. Which one is NOT used in making a wax crayon?
   A. paint
   B. Bel wax
   C. paraffin wax
   D. colour pigment
2. Which factor is NOT considered when drawing two overlapping cylindrical forms?
   A. Proportion of forms
   B. Balance of forms
   C. Variation of lines
   D. Inadequate space
3. The following are conventional mounting materials except:-
   A. Banana fibres
   B. Manilla paper
   C. Mounting board
   D. Catridge paper
4. Which one is NOT a 3-D artwork?
   A. sculpture
   B. pottery
   C. drawing
   D. marionette
5. The following are techniques used to decorate a modelled clay pot. Which one is NOT?
   A. Incising
   B. Embedding
   C. Tie and dye
   D. Stamping
6. Which one is NOT a primary colour?
   A. Green
   B. Blue
   C. Yellow
   D. Red
7. Grade six learners were told by their Art and Craft teacher to make a collage. Which of the materials is NOT needed?
   A. water

B. sand
C. glue
D. picture from a newspaper

8. Mama Joyce makes pots for sale. Which one of the following materials she does not use?
   A. water
   B. clay soil
   C. sharp objects
   D. metal strips
9. Primary colours when mixed with secondary colours in equal amounts will produce _____ colours.
   A. Black
   B. Rainbow
   C. Tertiary
   D. Secondary
10.

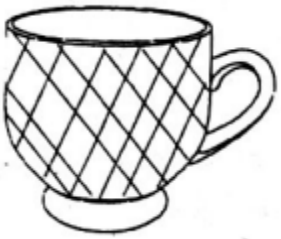

Which shading technique is used in the cup below?

   A. coiling
   B. stripling
   C. cross hatching
   D. Tonal variation

MUSIC ACTIVITIES

11.

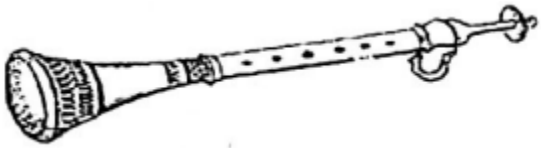

Which Musical instrument is drawn below?

   A. Nzumari
   B. Bung'o
   C. Chivoti
   D. Biringi
12.

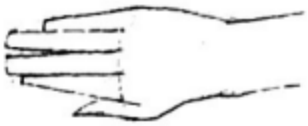

Which sound is represented by the hand sign below?

   A. d
   B. m

C. f
D. r

13. A flute is played by:-
    A. bowing
    B. shaking
    C. blowing
    D. hitting
14. Which one is NOT a part of a quaver
    A. head
    B. tail
    C. stem
    D. abdomen
15. Which one of the following is a way appreciating rhythms? By
    A. Crying
    B. Wailing
    C. Walking
    D. Clapping
16. The arrangement of notes of different pitches and directions sung is called:-
    A. Rhythm
    B. Tempo
    C. Melody
    D. mood
17. Dancers decorate their bodies using paints to make patterns. This is called:-
    A. Body ornaments
    B. Body costumes
    C. Body colouring
    D. Body adornment
18. Songs sung to soothe babies is classified as:-
    A. Sacred songs
    B. Lullaby songs
    C. Folk songs
    D. Action songs
19.

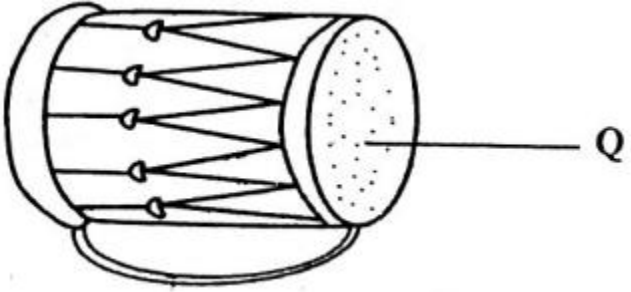

What is the name given to the part marked Q in the musical instrument below?

    A. Membrane
    B. Sound box
    C. Sling
    D. Resonator
20. Which one of the following countries does NOT sing the East African Anthem?

A. Uganda
B. Ethiopia
C. Rwanda
D. Democratic Republic of Congo

SOCIAL STUDIES ACTIVITIES

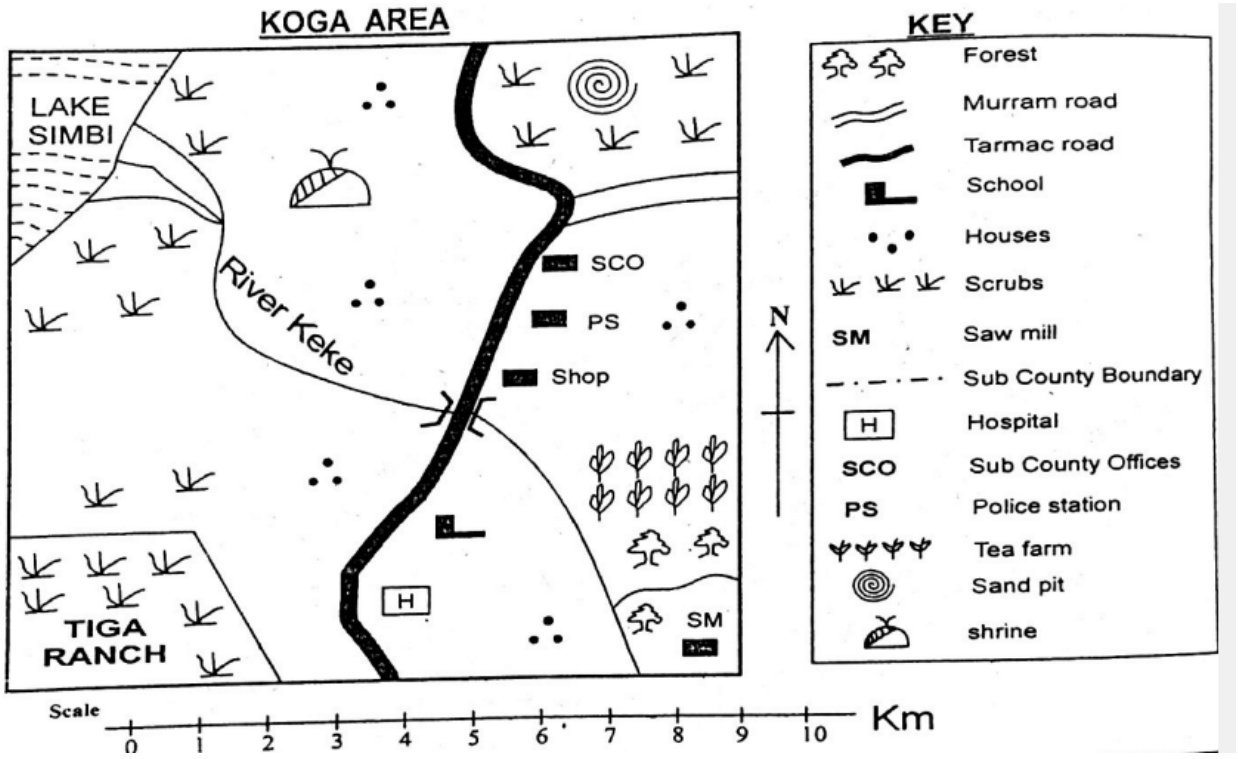

21. What is the direction of the sand pit from Tiga Ranch?
    A. South West
    B. North East
    C. South East
    D. North West
22. Most people in Koga area are mainly:-
    A. Traditionalists
    B. Muslims
    C. Pagans
    D. Christians
23. Which economic activity is NOT likely to be carried out in Koga Area?
    A. Mining
    B. Lumbering
    C. Cattle keeping
    D. Fishing

24. Which feature is NOT found along River Keke?
    A. Estuary
    B. Delta
    C. Confluence
    D. Tributaries
25. What is the climate of South East part of Kega Area?
    A. Hot and dry
    B. Hot and Wet
    C. Cool and Wet
    D. Cool and warm

Study the poster below.

TAXES	GRANTS
LOANS	COUNTERFINES

26. From the above posters, the message communicated is

    A. types of expenditure
    B. sources of foreign exchange
    C. sources of revenue
    D. types of taxes.

27. Which country borders Kenya to the North West?
    A. Ethiopia
    B. Uganda
    C. South Sudan
    D. Tanzania
28. Which one of the following is NOT an element of weather?
    A. Temperature
    B. Wind
    C. Raingauge
    D. Sunshine
29. The following are characteristics of a certain climatic region in Kenya.
    A. ***Has low temperatures***
    B. ***It is cool and wet***
    C. ***It receives rainfall of between 1200mm-2000mm anually.***
    D. ***It covers parts of Rift valley***.

    The above climate is likely to be:-
        A. Desert climate
        B. Equitorial climate
        C. Tropical climate
        D. Mountain climate.
30. Which one is NOT a historic built environment in Kenya?

A. Museums
B. Cultural centres
C. Tall buildings
D. Monuments

31. The largest Lake in Kenya is:-

A. Lake Turkana
B. Lake Victoria
C. Lake Elementaita
D. Lake Naivasha

32. A family is a group of people related by the following except:-

A. Fore father
B. Blood
C. Adoption
D. Marriage

Use the map of Kenya to answer questions 36-39.

33. Which one of the following minerals is correctly matched with the method of mining?

A. Gold - Dredging.
B. Copper - Deep shaft.
C. Limestone - Open cast.
D. Soda ash - Drilling. 30.

34. Grade 4 learners were asked by their socia! studies teacher to give the main reason why they started an entrepreneurship project in their school, who among them gave the correct answer?

A. Amina- To make use of locally available resources.
B. Peter - To help the school in buying land.
C. Margaret - To help themn raise income.
D. William - To help them create employment in school

35. The headteacher of Kabarak Primary Schoool sabarak Primary School invited Mr. Kigen one of the officers from East African Community to talk about challenges facing the organization. Which one of the following was not mentioned as a challenge?

A. Poor roads.
B. Mistrust among members.
C. Use of a common currency.
D. Natural calamities.

36. Below are examples of rights and freedoms of Kenya citizens.

i. Freedom of Movement.
ii. Right to health care.
iii. Right to fair pay.
iv. Righi to privacy
v. freedom of speech.
The Which one of these rights and freedoms are grouped as social?

A. (ii) and (iv)
B. (i) and (v)
C. (iii) and (iv)
D. (i) and (ii)

A. Which means of transport is suitable for transporting horticultural crops to European market?

A. Pipeline
B. Water
C. Road
D. Air

37. Which one was the title of the Maasai leader?

A. Nabongo
B. Kivoi
C. Oloibon
D. Moran

38. Three of the following communities belong to the Western Bantus except:-

A. Abaluyia
B. Abakuria
C. Abagusii
D. Abasuba

39. The mangrove vegetation in Kenya is found:-

A. in the highlands
B. along the coastal regions
C. in swampy areas
D. along the rivers

CHRISTIAN RELIGIOUS ACTIVITIES

41. John the Baptist's preaching was about:-
    A. The day of passover
    B. Repentance and forgiveness
    C. Revenge bad for worse
    D. Going to the wilderness
42. Which book of the Bible tells christians that God has good plans for their future?
    A. Jeremiah
    B. Genesis
    C. Luke
    D. Mathew
43. King Solomon used _____ to solve difficult cases.
    A. talents
    B. abilities
    C. knowledge
    D. wisdom
44. How did Adam and Eve disobey God? By:-
    A. Selling the fruit of knowledge.
    B. Cultivating the land.
    C. Eating the fruit in the middle tree,
    D. Running away form the garden of Eden.
45. Human beings are different from the rest of God's creation because they:-
    A. Walk like God
    B. Pray to God
    C. Talk like God
    D. Were created in God's image.
46. The book of Exodus was written by:-
    A. David
    B. Moses
    C. Paul
    D. Solomon
47. Who among the following visited Jesus at night?
    A. Lazarus
    B. Thomas
    C. Justus
    D. Nicodemus
48. Which one is NOT a fruit of the Holy spirit?
    A. Kindness
    B. Self control
    C. Faith
    D. Gentleness
49. Why is it important to show respect to the elderly?
    A. grow in adulthood
    B. get money
    C. be cursed

D. be rewarded by God.

50. All our prayers are answered by _____

A. Our teachers
B. Our parents
C. Our elders
D. God