# GEADE 2 END OF TERM II

# HOLIDAY HOMEWORK

## KENYA EDUCATORS CONSULTANCY ASSESMENTS

*A Compilation of Assessment & Revision Questions Covering the syllabus upto the End of term 2 as per the curriculum design*

***ALL SUBJECTS TESTED***

***All the learners should attempt the questions at the back of their exercise books and revise the questions by the use of the marking schemes provided during the August 2023 Holidays!***

**For Marking Schemes Contact**

**0724333200 / 0768321553 or**

***Order online at:***

***www.kenyaeducators.co.ke***

**Compiled and Distributed by Kenya Educators Consultancy, P.O.BOX 15400-00500, Nairobi.**
**Tel 0724333200 E-mail kenyaeducators@gmail.com. ORDER MARKING SCHEMES & SIMILAR RESOURCES AT www.kenyaeducators.co.ke or Contact 0724333200/0768321553/0795491185**

# ENGLISH ACTIVITIES GRADE 2 HOLIDAY ASSIGNMENT BOOKLET (Volume 1)

**TASK 1: LISTENING AND SPEAKING**

Answer the following questions that the teacher will ask you orally (5mks)

1. Name two things found in the classroom.
    a. State two activities that you do at home.
    b. Spell the word 'calendar'.
    c. Name one means of transport.
    d. Which is the seventh month of the year?

**TASK 2: READING ALOUD**

2. Read the story below aloud. (10mks)
   Little monkey was ready for school bu he could not find his bag. It was not beside the door. It was not in the cupboard. It was not on the table. Little monkey looked under his bed. The bag was there. He was very happy to find it. Little monkey took the bag and left.

**TASK 3: GRAMMAR**

3. Use 'was' or 'were to complete the sentences. (4mks)
    a. There____ some learners writing in class
    b. He____at the gate.
    c. The girls___sweeping the compound
    d. ___Mary in the house?
4. Fill in the gaps (3mks)
    a. b_cycl_
    b. b_at
    c. tr _ _n
5. Find and circle the words below in the puzzle. (4mks)

| | | | | | | | | |
|---|---|---|---|---|---|---|---|---|
| d | a | j | c | o | o | k | h | v |
| c | k | k | l | a | t | l | m | n |
| u | g | p | e | 0 | w | a | s | h |
| d | f | s | a | v | j | k | w | d |
| p | l | a | n | t | b | q | e | l |
| d | f | o | b | n | j | k | e | z |
| c | x | t | y | u | l | m | p | o |

©Copyright Kenya Educators Consultancy Compilation & Publication (www.kenyaeducators.co.ke) Contact 0724333200/0768321553 for answers

a. sweep
b. wash
c. plant
d. cook

6. Write the plurals (4mks)
   a. berry
   b. shelf
   c. family
   d. child
7. Add '-ing' to the words in brackkets and use them to fill in the blanks spaces. (5mks)
   a. Auma is___at the joke. (laugh)
   b. The cows are___green leaves. (eat)
   c. Peter is___near the fence. (stand)
   d. They are___mangoes from the tree. (pick)
   e. The worker is___the cart. (push)

**TASK 4: COMPREHENSION**

8. Read the story below and answer the question. (5mks)
   Jane and her mother were cleaning the house. Jane was sweeping the sitting room. Her mother was mopping the kitchen. Jane saw a big cockroach on the wall. She pointed at the wall and called her mother. The cockroach moved down the wall. Jane jumped back and shouted. Her mother came to the sitting room quickly. She hit the cockroach with a broom. She used a dustpan to carry it outside the house.
   a. Jane and her mother were__the house.
   b. Jane saw a__cockroach.
   c. Where did Jane see the cockroach?
   d. What did the mother do to the cockroach?
   e. What is the work.of dustpan?

**TASK 5: GUIDED WRITING**

9. Write ten sentences about: (10mks)
   **MY TEACHER**

©Copyright Kenya Educators Consultancy Compilation & Publication (www.kenyaeducators.co.ke) Contact 0724333200/0768321553 for answers

# HYGIENE ACTIVITIES GRADE 2 HOLIDAY ASSIGNMENT BOOKLET (Volume 1)

1. A___ is a personal item (toothpaste, towel, textbook)
2. We can clean a___ using warm salty water. (toothbrush, hairbrush, handkerchief)
3. Personal items should not be shared so that we don't spread or get___ (them, germs, clean)
4.

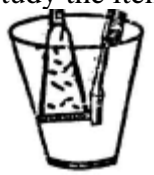

Study the items below.

   The items above can be used to clean our (tongue, hair, shoes)
5.

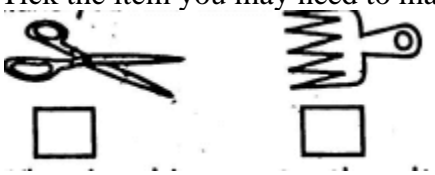

Tick the item you may need to make you hair neat.

6. When brushing our teeth, salt can be used instead of___(a toothbrush, water, toothpaste)

**Match the given foods to their tastes.**

7. Salt sweet
8. Lemon bitter
9. Honey salty
10. Ginger sour
11. We eat the seeds of___(sugarcane, cabbages, maize)
12. ___of sukumawiki are eaten as food. (Stems, Fruits, Leaves)
13. ___can be eaten as a snack. (Potatoes, Popcorns, Porridge)
14. Eating snacks between meals makes us___ (weak, healthy, sleep)
15. For good health, we should take___meals a day. (four, two, three)
16. It is good to eat___food. (more, enough, little)
17. Breakfast is the food eaten in the___ (morning, afternoon, evening)

©Copyright Kenya Educators Consultancy Compilation & Publication (www.kenyaeducators.co.ke) Contact 0724333200/0768321553 for answers

18. When we eat too much, food we can___ (faint, vomit, cough)
19. Dental floss can be used to clean between our___ (eyes, teeth, ears)
20. Water used for rinsing school uniform can again be used for___(mopping, cooking, drinking)
21. A___is likely to be found in the bedroom. (pillow, bicycle, tree)
22. Second hand smoke is dangerous because it affects our___(lungs, teeth, mouth)

©Copyright Kenya Educators Consultancy Compilation & Publication (www.kenyaeducators.co.ke) Contact 0724333200/0768321553 for answers

# HYGIENE & NUTRITION ACTIVITIES GRADE 2 HOLIDAY ASSIGNMENT BOOKLET (Volume 1)

1. ___is the food we eat in the morning. (1mk)
2. Write two good oral habits (2mks)
3. List two rooms found in a house (2mks)
4. If you do not have a sponge, you can use___to wash utensils. (1mk)
5. Name one dangerous thing that people smoke.(1mk)
6. What is water contamination?(1mk)
7. Left over pieces of soap can be used to make___ (1mk)
8.

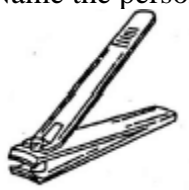

Name the personal item drawn below. (1 mk)

# ENVIRONMENTAL ACTIVITIES GRADE 2 HOLIDAY ASSIGNMENT BOOKLET (Volume 1)

1. Name one type of cloth worn during a sunny day.
2. Name two items that are used for storing water.
3. A vehicle that transport water is known as
4. __soil makes long ribbons when wet.
5. List any two plants
6. Cat help to keep___away.
7. Write down one way of caring for animals
8. The___of a plant are found in the ground.

©Copyright Kenya Educators Consultancy Compilation & Publication (www.kenyaeducators.co.ke) Contact 0724333200/0768321553 for answers

# RELIGIOUS ACTIVITIES GRADE 2 HOLIDAY ASSIGNMENT BOOKLET (Volume 1)

1. ___created us in his image.
2. Grandfather, uncle and aunts are members of a___family.
3. List three things we share at home.
4. The moon and stars give us light at___
5. The___is the word of God.
6. The Old Testament has___books.
7. God called Samuel___times.
8. God told____to build an ark.

# MOVEMENT ACTIVITIES GRADE 2 HOLIDAY ASSIGNMENT BOOKLET (Volume 1)

1. Name two forms found in the environment
2. The texture of a basket is
3. Name the tools shown below

a) 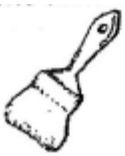

b) 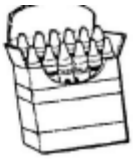

4. Which new colours do you get on mixing the following
   a. Red + green =
   b. Blue + yellow =
   c. Blue + red =
5. Name two types of patterns

©Copyright Kenya Educators Consultancy Compilation & Publication (www.kenyaeducators.co.ke) Contact 0724333200/0768321553 for answers

# MUSIC ACTIVITIES GRADE 2
# HOLIDAY ASSIGNMENT BOOKLET
# (Volume 1)

1. Name to occassions where songs are sung
2. We should stand at when we sing the national anthem.
3. The fastness or slowness of music is called.
4. Songs that children sing as they play are known as___
5. Name the props shown below

a) 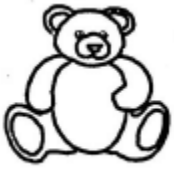

b) 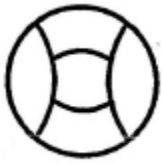

6. Wind instruments are played by___
7. Name any two wind instruments

©Copyright Kenya Educators Consultancy Compilation & Publication (www.kenyaeducators.co.ke) Contact 0724333200/0768321553 for answers

# KISWAHILI ACTIVITIES GRADE 2 HOLIDAY ASSIGNMENT BOOKLET (Volume 1)

**SEHEMU YA 1: KUSIKILIZA NA KUZUNGUMZA**

1. Familia yako ina watu wangapi?
2. Unao ndugu wangapi?
3. Ni nani huwapikia katika familia yenu?
4. Wewe na familia yako mnaishi wapi?
5. Nyinyi husaidiana vipi katika familia yako?

**SEHEMU YA 2: KUSOMA**

Zoezi la 1: Kusoma kwa sauti.

Wiki iliyopita, nilihudhuria sherehe ya harusi. Ilikuwa ni wikendi njema. Joto lilikuwa la kadiri. Watu wengi walikuwa shereheni. Nilisimama na kuwatazama.

Alama 10

Zoezi la 2: Kusoma kwa Ufahamu.

Soma hadithi na ujibu maswali yafuatayo.

Jumamosi iliyopita, shangazi yangu alitutembelea. Hakuwa ametutembelea kwa muda wa wiki mbili. Aliniletea peremende na biskuti. Baba na mama walifurahi mno kumwona. Hata hivyo, nilikuwa na furahi kuliko wao. Siku iliyofuata, Jumapili, mimi na shangazi tulienda kanisani ambapo tuliimba na kumchezea Mungu. Ilikuwa ni siku njema.

11. Shangazi wa mwandishi aliwatembelea siku ya.
12. Shangazi wa mwandishi alimletea mwandishi
13. Mwandishi alienda kanisani pamoja na
14. Kina mwandishi walienda kanisani siku ya
15. Walipokuwa kanisani, waliimba na kumchezea.

**SEHEMU YA 3: SARUFI**

Andika sentensi hizi katika wakati uliopo.

16. Nilichora kibonzo ubaoni.
17. Tutaandika barua.
18. Nitamsaidia rafiki yangu.
19. Tuliongea kwa sauti.

**Tumia maneno uliyopewa kujazia vihashe. (vizuri , vibaya)**

*©Copyright Kenya Educators Consultancy Compilation & Publication (www.kenyaeducators.co.ke) Contact 0724333200/0768321553 for answers*

20. Viazi___vilitupwa jaani.
21. Aliongea___kwa heshima.
22. Wananchi walimchapa___mwizi yule.

**Chagua jibu bora zaidi kutoka mabanoni.**

23. Kidole___ni cha mtoto. (huyu, hiki, ile)
24. Mama___ni mpole. (wao, yangu, lake)
25. Shule___imepakwa rangi. (hii, lao, changu)

**SEHEMU YA 4: KUANDIKA**
"Ziandike upya sentensi hizi kwa hati nadhifu.

26. Jana nilienda kwa nyanya.
27. Nilipofika nilimkuta akiota jua.
28. Alinipikia uji wa wimbi.
29. Niliufurahia uji huo.
30. Nilimshukuru sana nyanya yangu.

©Copyright Kenya Educators Consultancy Compilation & Publication (www.kenyaeducators.co.ke) Contact 0724333200/0768321553 for answers

# MWONGOZO WA KUSAHIHISHA

(Sahihisha 1-10)

11. Jumamosi
12. peremende na biskuti
13. shangazi
14. Jumapili
15. Mungu
16. Nachora kibonzo kibaoni
17. Tunaandika barua
18. Namsaidia rafiki yangu
19. Tunaongea kwa saut
20. vibaya
21. vizuri
22. vibaya
23. hiki
24. yangu
25. hii

(Sahihisha 26-28)

©Copyright Kenya Educators Consultancy Compilation & Publication (www.kenyaeducators.co.ke) Contact 0724333200/0768321553 for answers

# MATHEMATICS ACTIVITIES GRADE 2 HOLIDAY ASSIGNMENT BOOKLET (Volume 1)

**Count and write the number**

1. 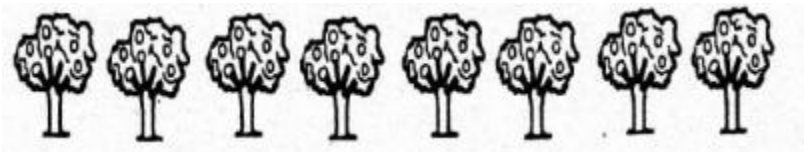 = _____

2. 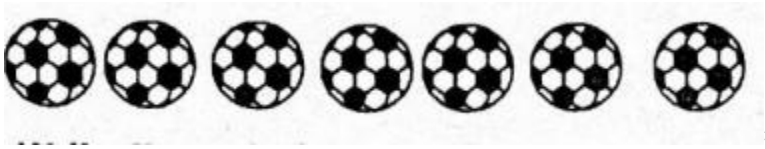 = _____

**Write the missing number**

3. 14, 16, 18, _____, _____
4. 60, 55, 50, _____, _____

**What fraction is shaded?**

5. 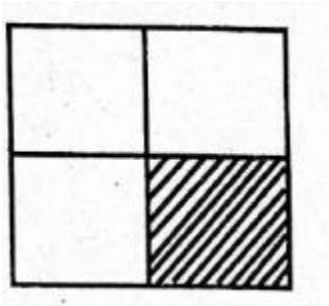 _____

©Copyright Kenya Educators Consultancy Compilation & Publication (www.kenyaeducators.co.ke) Contact 0724333200/0768321553 for answers

6.

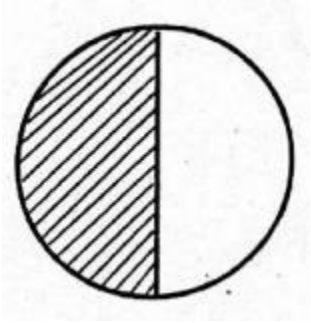

_____

**Add**

7. 92 + 6 =
8. 35 + 4 =
9. 8 + 20 =
10. 45
    + 3
    _____
11. 74
    + 5
    _____
12. 13 − 8 =
13. 9
    − 6
    _____
14. 20 − 9 =

**Write the missing number**

15. 3 + _____= 9
16. 4 + _____=10
17. _____ − 8 = 3
18. 9 − _____ = 5
19.

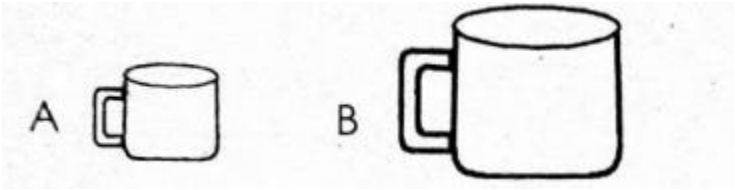

Which one holds more?

What is the time?

20. Which is the third day of the week? _____
21. Which is heavier? _____
22. How many 10 shilling coins are there in 20 shillings?
    _____
23. How much is a pencil? _____
24. How much is a pencil and a rubber? _____

©Copyright Kenya Educators Consultancy Compilation & Publication
(www.kenyaeducators.co.ke) Contact 0724333200/0768321553 for answers

25. James had **Sh. 50**. He bought a book. How much was he given back?

_____

Multiply

26. 2 + 2 + 2 + 2 = _____ _____ × _____ = _____
27. 4 x 5 =
28. 3 × 4 =
29. 10 x 8 =

Divide

30. 8 ÷ 4 =
31. 12 ÷ 6 =
32. 10 ÷ 2 =
33. 9 ÷ 3 =
34. A year has _____ months.
35. The month of April has _____ days.
36. Which month has 28 or 29 days? _____
37. 2 weeks = _____ days
38. Multiply 3 by 3 _____
39. 5 × 0 = _____

**Write in words**

40. 2 _____
41. 40 _____
42. 12 _____
43. 16 _____
44. 10 _____

©Copyright Kenya Educators Consultancy Compilation & Publication (www.kenyaeducators.co.ke) Contact 0724333200/0768321553 for answers